Count one more and one less

1

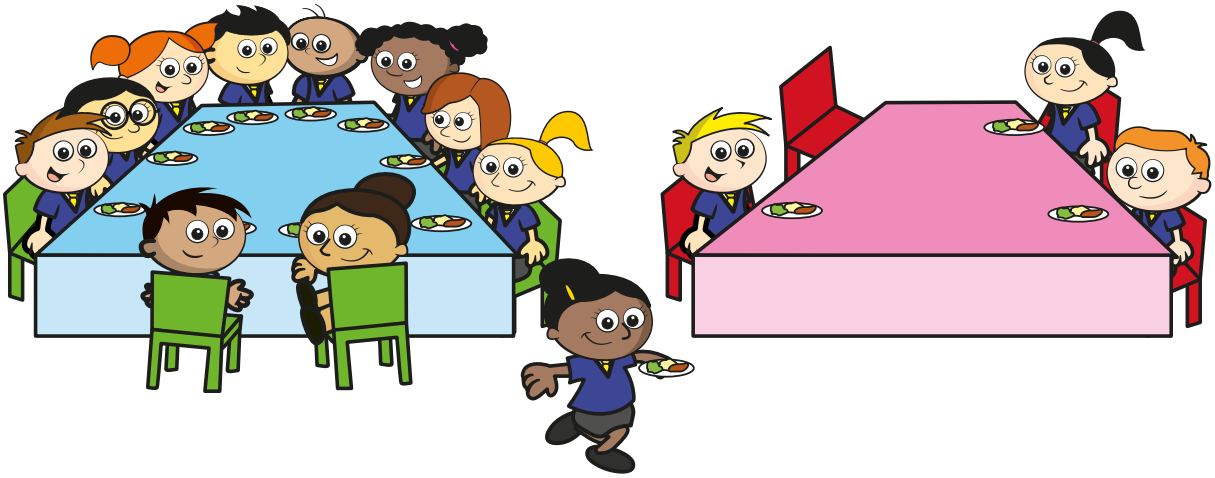

a) There are 13 children sitting down.

One more child sits down.

How many children are sitting down now?

b)

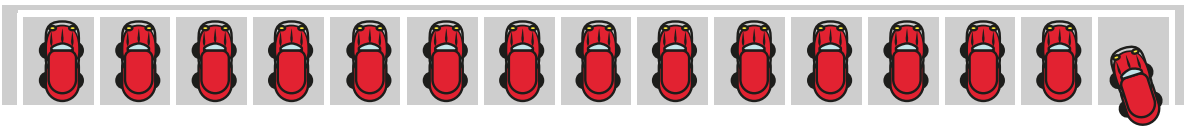

There are 15 cars in a car park.

One car leaves.

How many cars are in the car park now?

What is the same about your answers?

2 Colour these numbers on the track.

- One less than 19
- One more than 14
- One more than 11

10	11	12	13	14	15	16	17	18	19	20

3

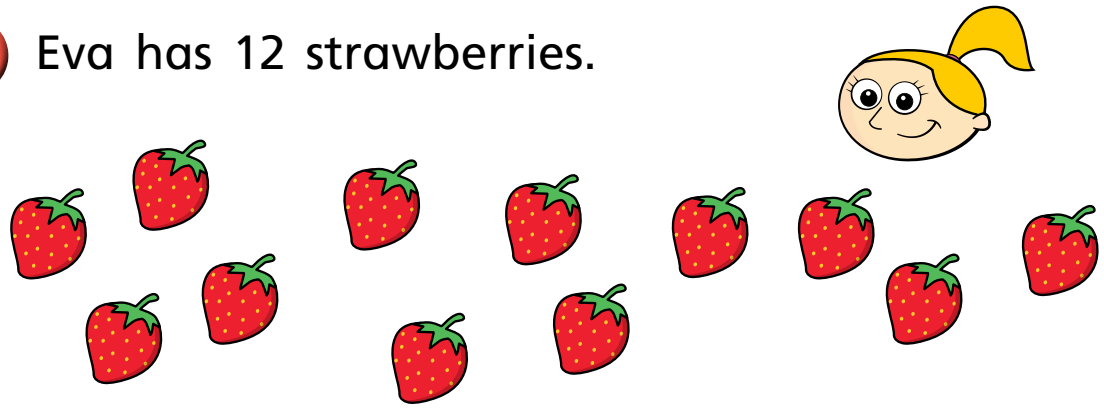

Eva has 12 strawberries.

Her sister gives her one more strawberry.

How many strawberries does Eva have now? ☐

4 Complete the sentences.

a) One more than 17 is ☐

b) One less than twenty is _____.

c) One less than 1 ten and 5 ones is ☐

5 Complete the sentences.

a) ☐ is one less than 19

b) ☐ is one more than 11

c) 1 ten and 7 ones is one _____ than 16

6 How many ways can you complete the sentence?

One less than ☐ is one more than ☐

One less than ☐ is one more than ☐

One less than ☐ is one more than ☐

© White Rose Maths 2019

Count one more and one less

1

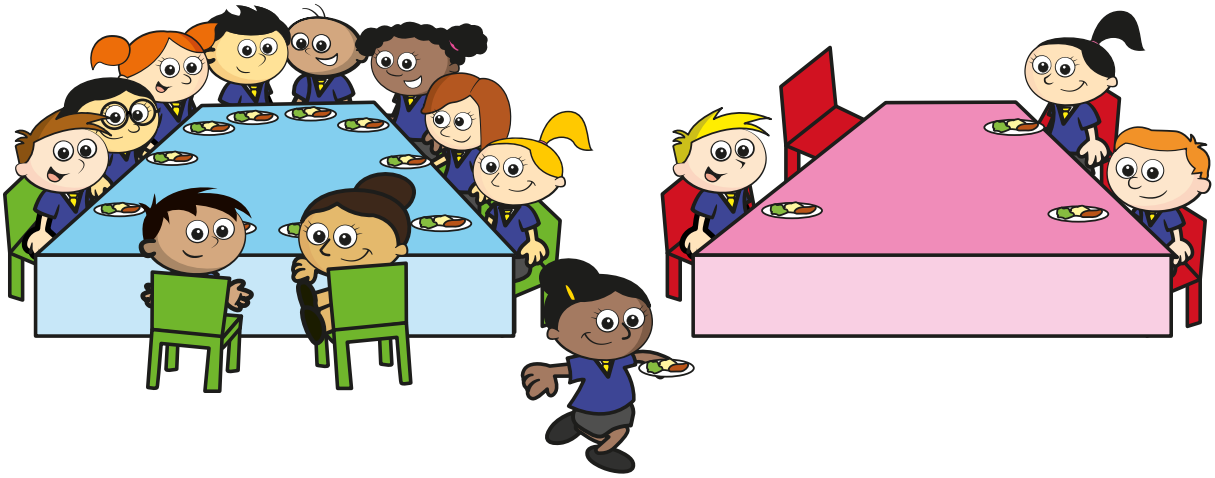

a) There are 13 children sitting down.

One more child sits down.

How many children are sitting down now?

14

b)

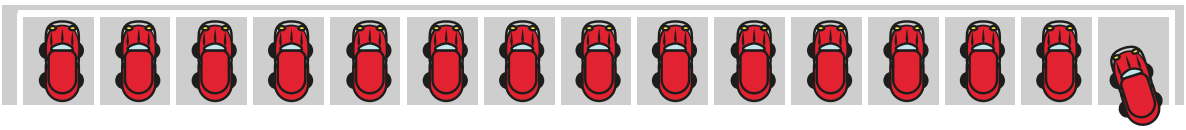

There are 15 cars in a car park.

One car leaves.

How many cars are in the car park now?

14

What is the same about your answers?

2 Colour these numbers on the track.

- One less than 19
- One more than 14
- One more than 11

10	11	12	13	14	15	16	17	18	19	20

3

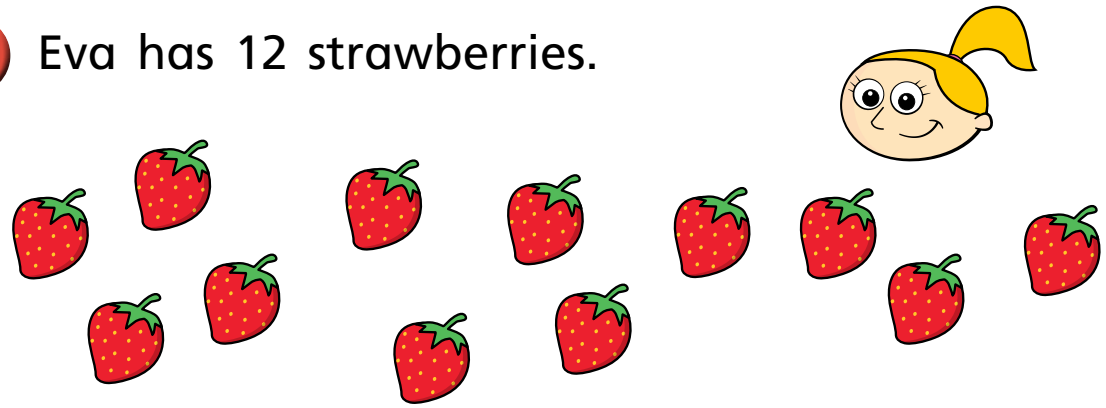

Eva has 12 strawberries.

Her sister gives her one more strawberry.

How many strawberries does Eva have now? 13

4 Complete the sentences.

a) One more than 17 is 18

b) One less than twenty is nineteen.

c) One less than 1 ten and 5 ones is 14

5 Complete the sentences.

a) 18 is one less than 19

b) 12 is one more than 11

c) 1 ten and 7 ones is one more than 16

6 How many ways can you complete the sentence? Various answers.

One less than ☐ is one more than ☐

One less than ☐ is one more than ☐

One less than ☐ is one more than ☐

© White Rose Maths 2019