Select money

1

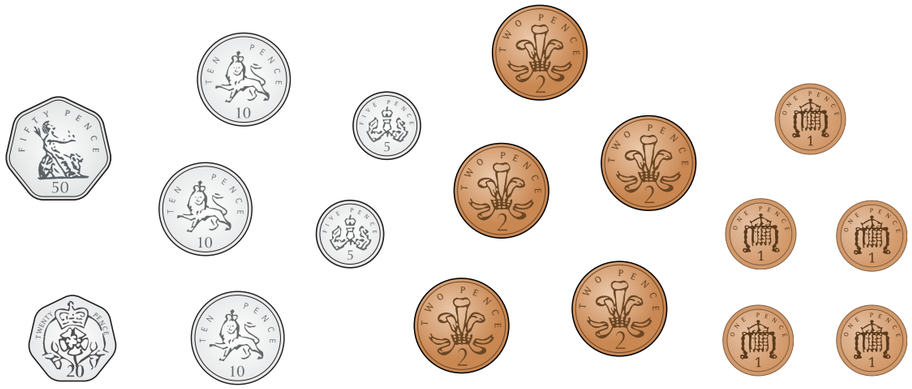

Circle 67p.

Is there another way to do it?

2

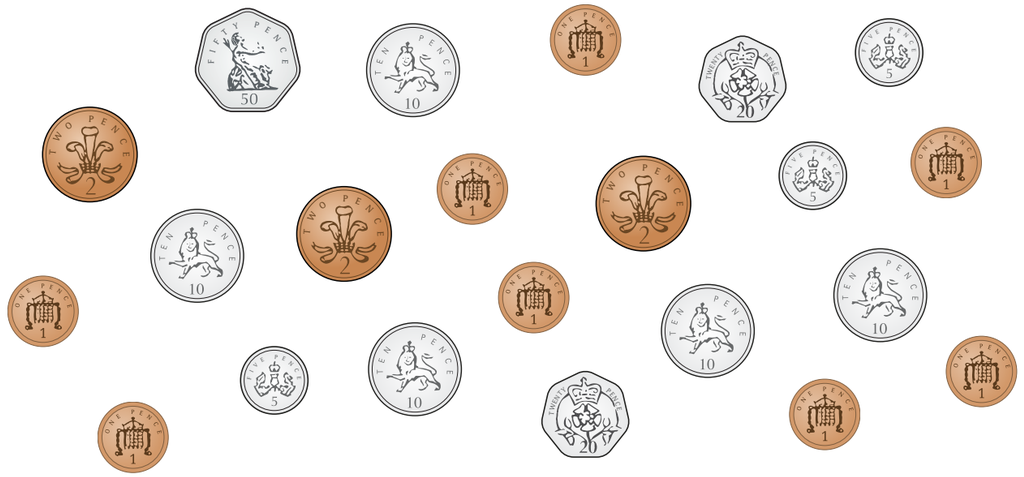

Circle three coins to show 57p.

3

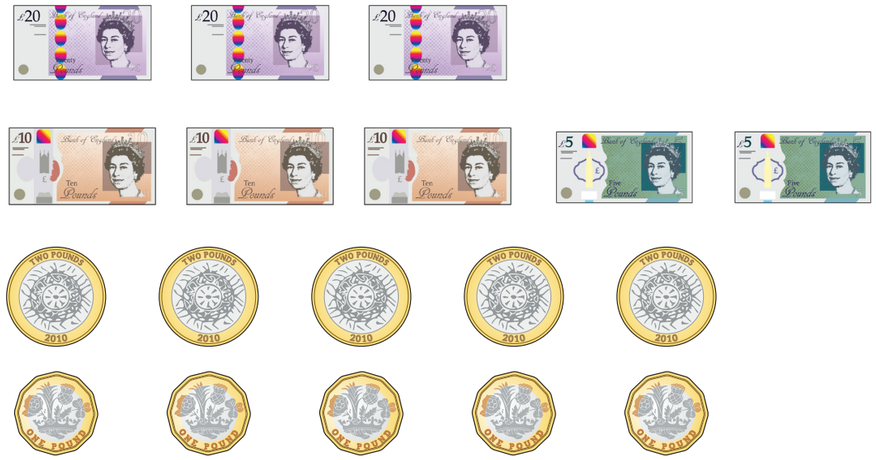

Circle £68

Is there another way to do it?

4

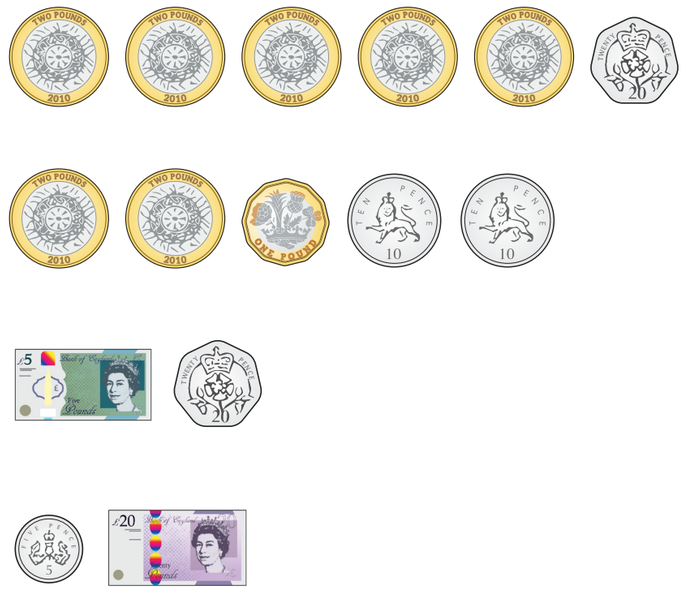

Which pictures do **not** show £5 and 20p?

Tick your answers.

© White Rose Maths 2019

5 Draw coins to show the amount of money.

a) 52p

b) £8

c) £2 and 23p

6 Tommy wants to buy this comic book.

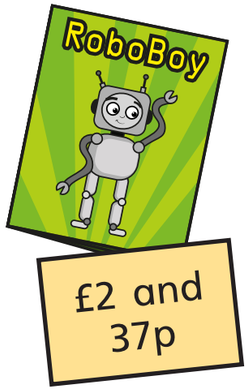

He has this money.

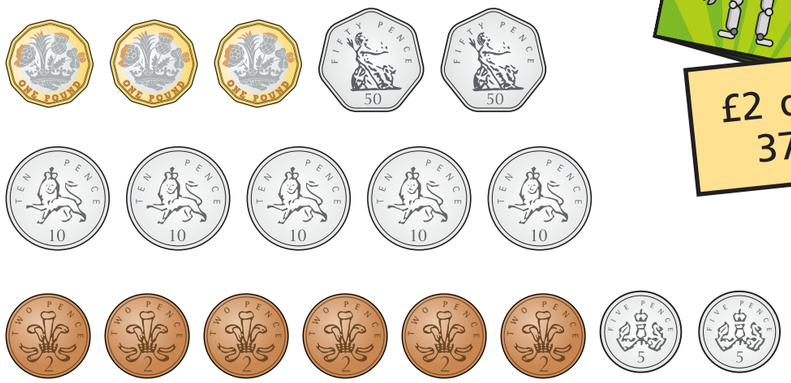

Circle the coins Tommy can use.

7

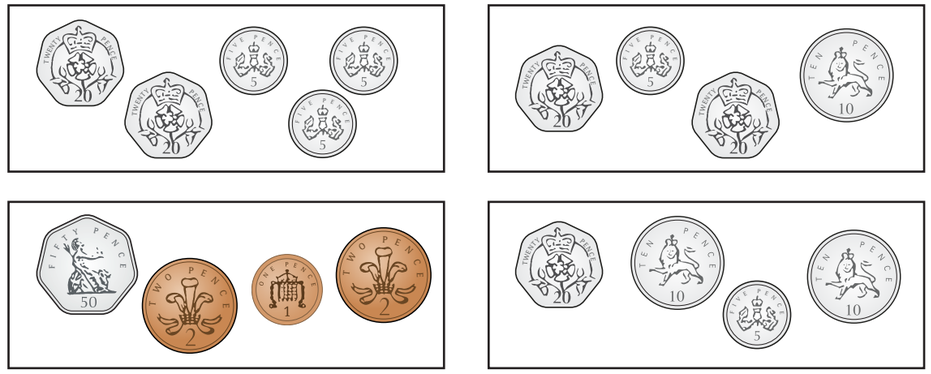

Which set of coins is the odd one out?

Tick your answer.

How did you work this out?

Compare answers with a partner.

© White Rose Maths 2019

Select money

1

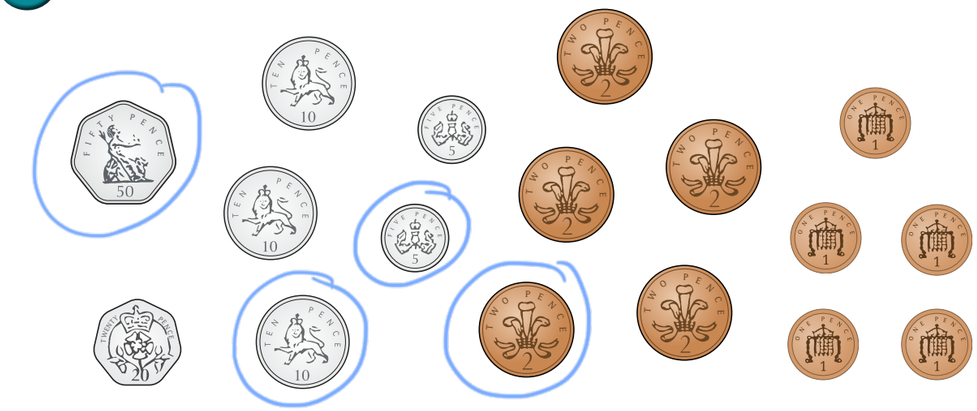

Circle 67p.

Is there another way to do it?

2

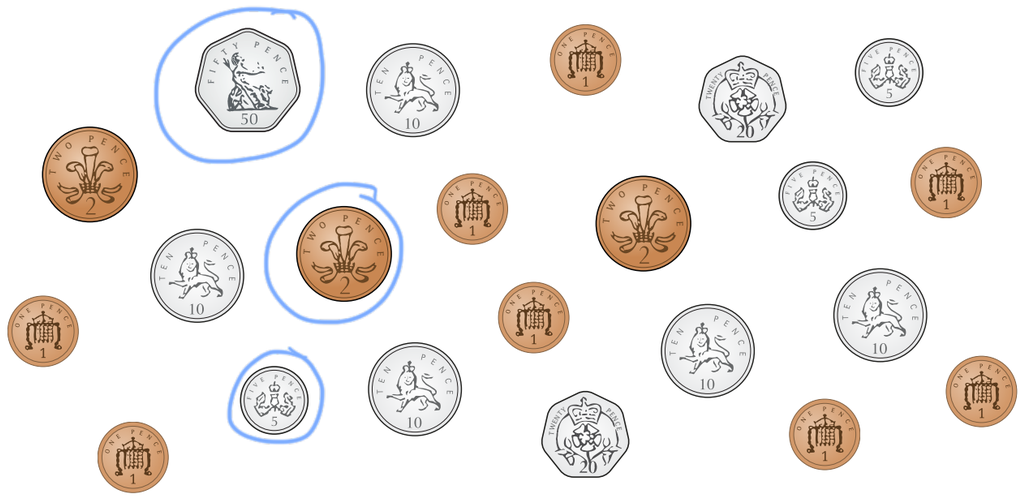

Circle three coins to show 57p.

3

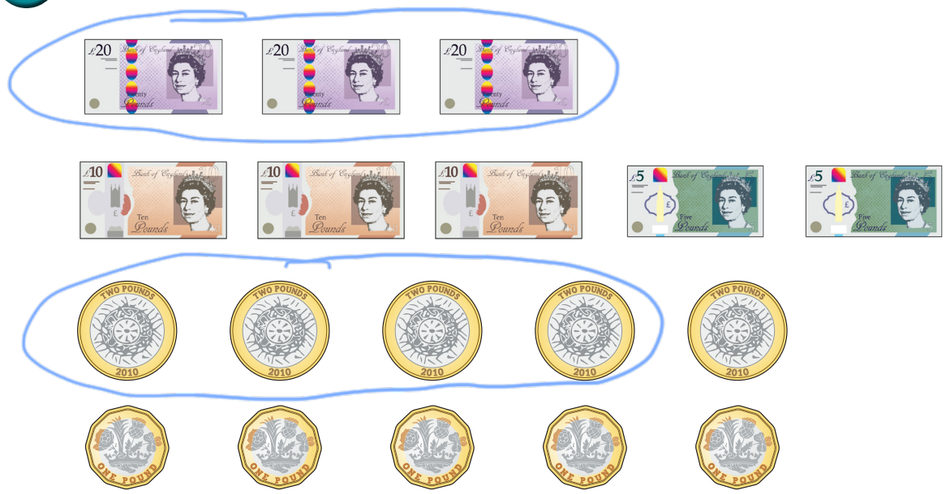

Circle £68

Is there another way to do it?

4 Which pictures do **not** show £5 and 20p?

Tick your answers.

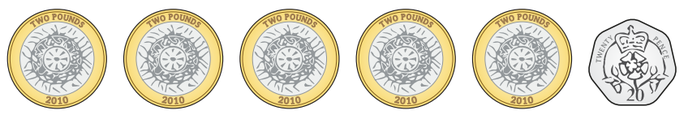

☑

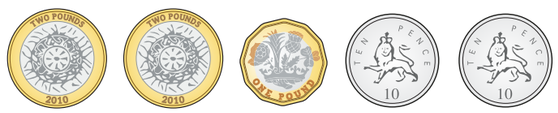

☐

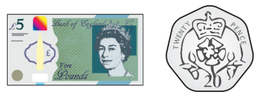

☐

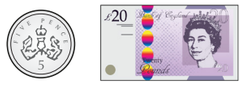

☑

© White Rose Maths 2019

5 Draw coins to show the amount of money.

a) 52p

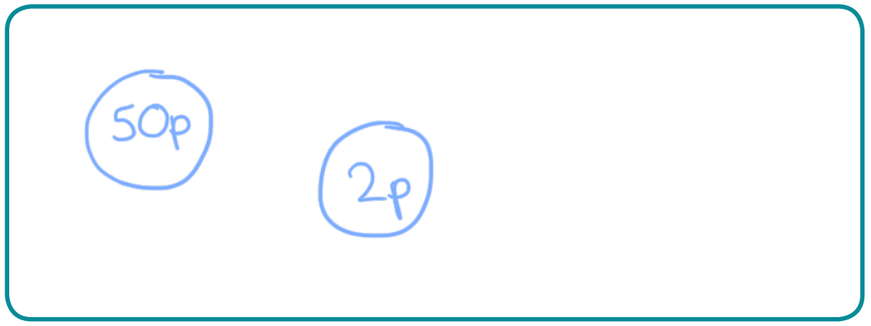

b) £8

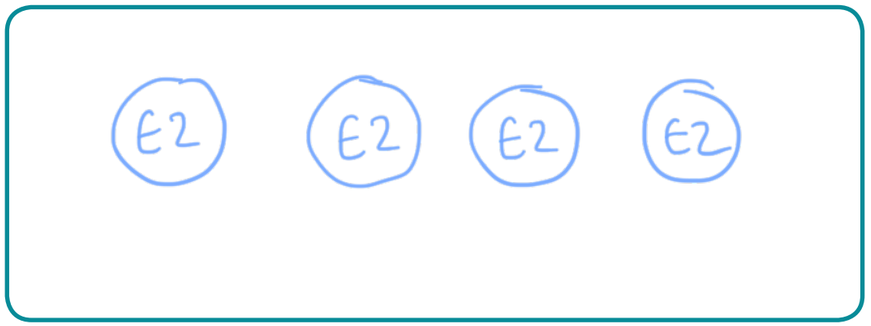

c)

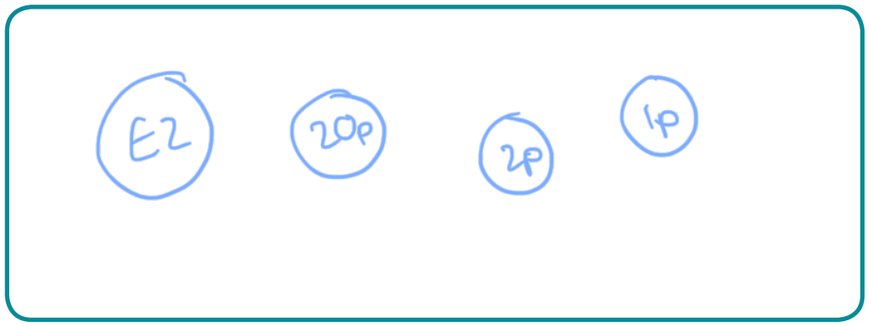

£2 and 23p

6 Tommy wants to buy this comic book.

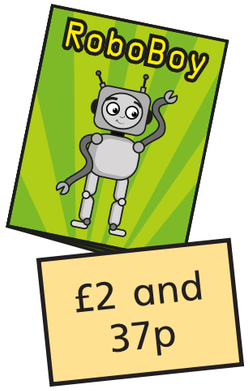

He has this money.

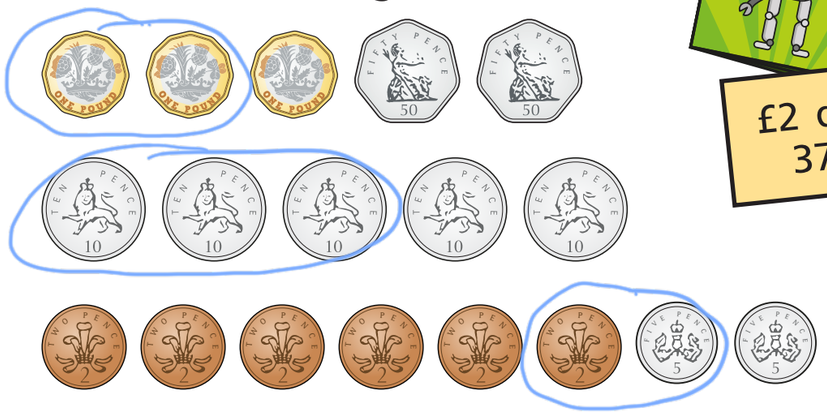

Circle the coins Tommy can use.

7

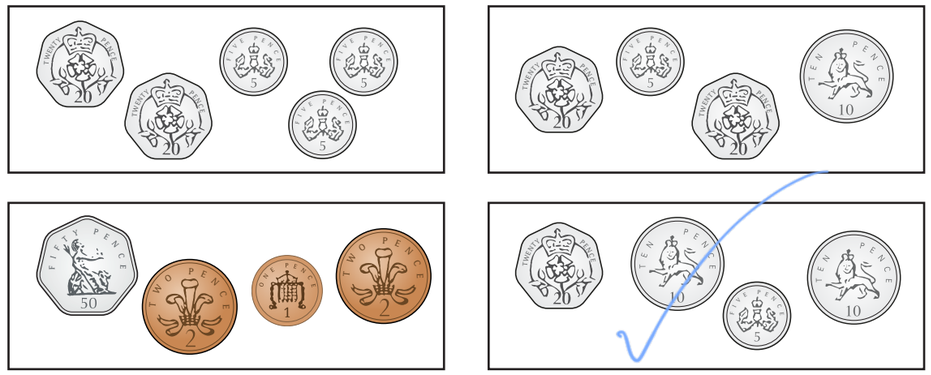

Which set of coins is the odd one out?

Tick your answer.

How did you work this out?

Compare answers with a partner.

© White Rose Maths 2019